World Cyber Olympiad (WCO)

Standard: I

Instructions:

There are three Sections and total 23 questions.
Attempt all the questions.
There is no negative marking for the wrong answers.
Time: 60 minutes

Doers Section

No. of Questions:17
Marks for each question: 4

1. Which of the following is a part of the computer?

   a. RAT

   b. CAT

   c. ELEPHANT

   d. MOUSE

2. Using a mouse we can control:

   a. Keyboard buttons

   b. The pointer on the screen

   c. The price of a computer

   d. None of the above

WORLD OLYMPIADS ASSOCIATION Be Future Ready

3. Which of the following is the picture of the monitor?

a	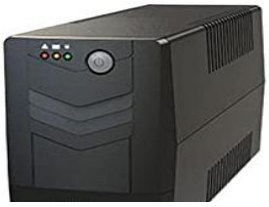
b	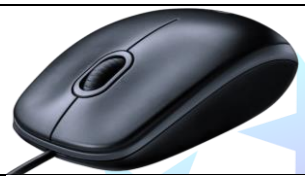
c	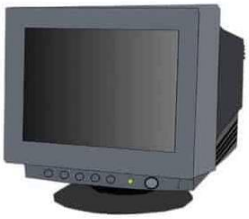 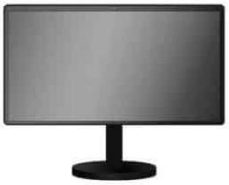 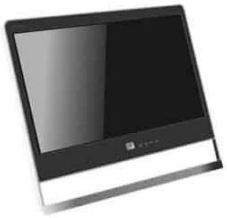
d	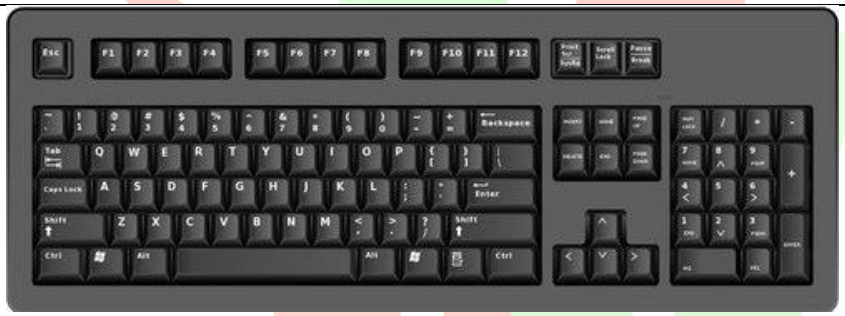

4. Which of the following key can be used to delete a letter: -

a. 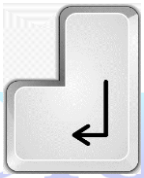

b. 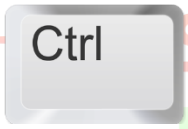

c. 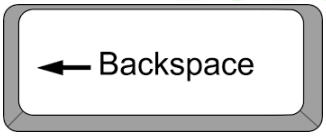

d. 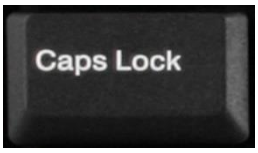

WORLD OLYMPIADS ASSOCIATION
Be Future Ready

5. Computers are made by _____

a. God.

b. Moon.

c. Sun.

d. Human.

6. Which key is used to type **capital or uppercase** letters?

a. 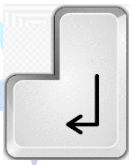

b. 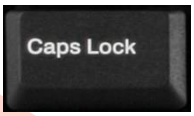

c. 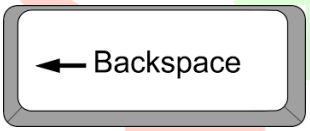

d. 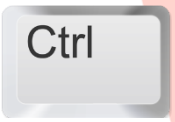

7. To open a file, generally, we do

a. Double click

b. Only right click

c. Only left click

d. Scroll pointer on the file

8. What can't be done using the computer?

a. Playing music

b. Mathematics Calculations

c. Playing game

d. Wear dress properly

WORLD OLYMPIADS ASSOCIATION
Be Future Ready

9. What is the correct way of using the computer?

a. bang with monitor

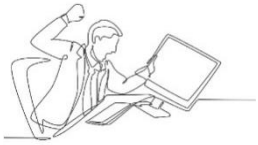

b. keeping eyes too close to monitor

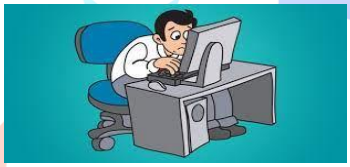

c. Sitting straight with the optimal distance between eye and monitor

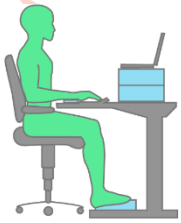

d. Punching keyboard

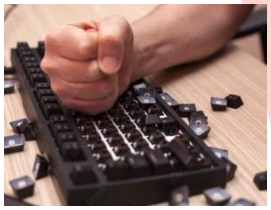

10. Which of the following is used to store the information or data on the computer?

a. Memory

b. Music

c. Keyboard

d. Games

WORLD OLYMPIADS ASSOCIATION
Be Future Ready

11. Which of the following is named incorrectly?

a. MONITOR

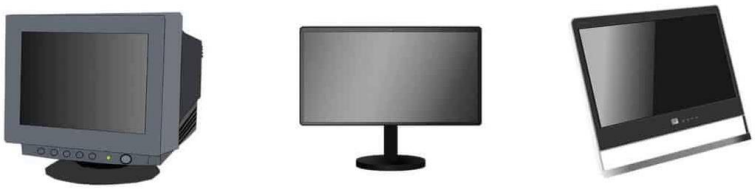

b. KEYBOARD

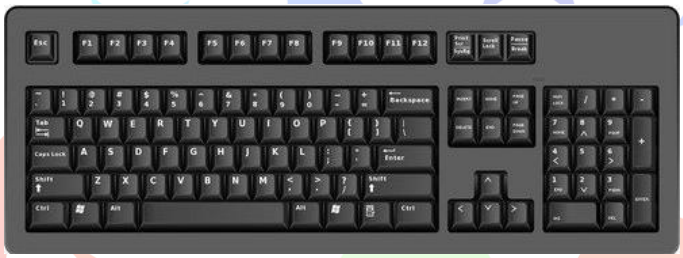

c.MOUSE

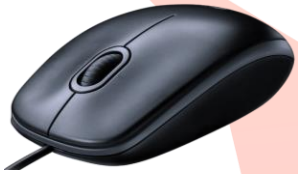

d. All are correct

12. What is the name of the longest key on the keyboard?

a. Control

b. Shift

c. Space key

d. Backspace

WORLD OLYMPIADS ASSOCIATION
Be Future Ready

13. The pointer (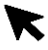) on the screen move as we move _____.

a.Monitor

b.Mouse

c.Keyboard

d.UPS

14. Computer is a machine that runs on

a. Petrol

b. Biscuits

c. Electricity

d. Milk

15. Choose the odd one out

a.	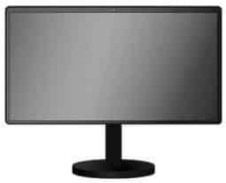
b.	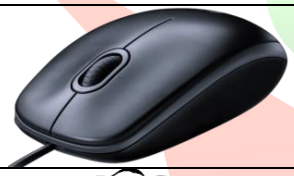
c.	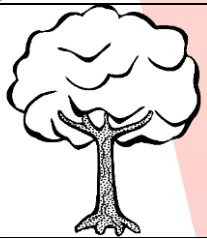
d.	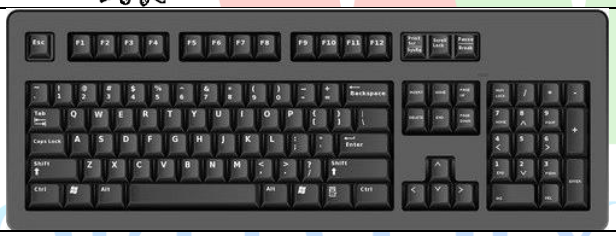

WORLD OLYMPIADS ASSOCIATION
Be Future Ready

16. Next number in the following sequence is

10, 13, 16, 19, __

a. 20

b. 16

c. 22

d. 21

17. Fill in the blanks with suitable words.

"*we can use* _____ *to* _____ *the letters.*"

a. keyboard, type

b. keyboard, play

c. mouse, type

d. monitor, play

Executors Section

No. of Questions: 4
Marks for each question: 5

18.

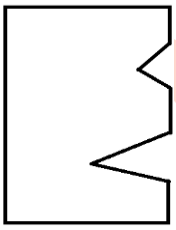

Which part can be joined in the following figure to make a rectangle?

a. 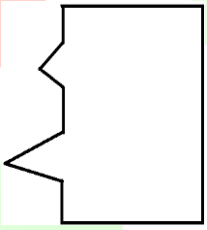

b. 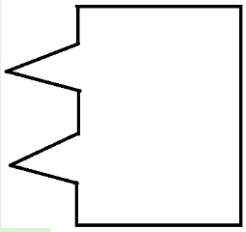

c. 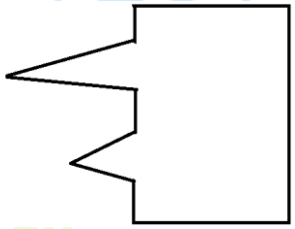

d. 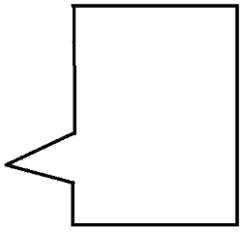

WORLD OLYMPIADS ASSOCIAT
Be Future Ready

19. How many of the following statements are correct?

I. Computers eat biscuits and drink milk at night.
II. Monitors are very strong and can't be damaged.
III. The keyboard controls the pointer on the screen.
IV. We should clean the computer system with water.

a. 0

b. 1

c. 2

d. 3

20. Which of the following key is not part of the keyboard?

a.	b.	c.	d.
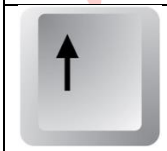	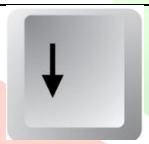	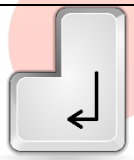	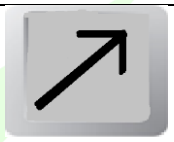

21. Choose the odd one out.

a	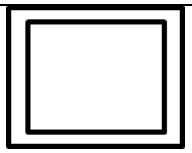
b	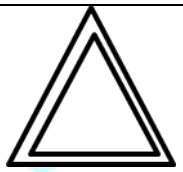
c	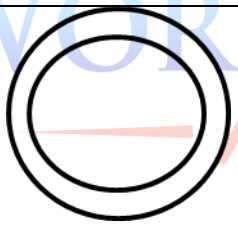
d	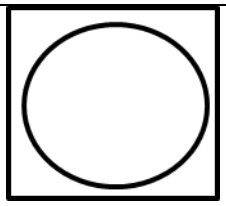

WORLD OLYMPIADS ASSOCIATION
Be Future Ready

Performers Section

No. of Questions: 2
Marks for each question: 6

22.

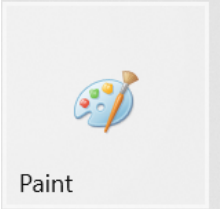

Match the tools used in the paint with their corresponding work:

A	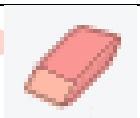	I	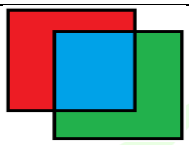 to fill color
B	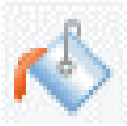	II	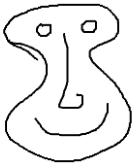 to draw any random shape
C	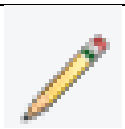	III	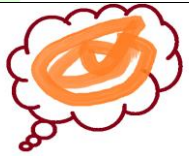 to fill color with brush
D	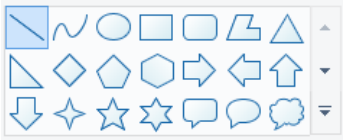	IV	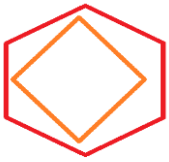 to draw shapes
E	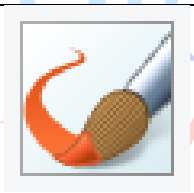	V	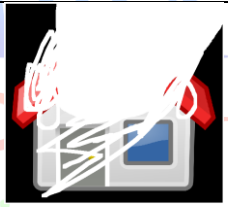 to erase something

a. A-V, B-I, C-II, D-IV, E-III

b. A-I, B-II, C-III, D-IV, E-V

c. A-II, B-III, C-V, D-I, E-IV

d. A-III, B-IV, C-V, D-II, E-I

WORLD OLYMPIADS ASSOCIATION
Be Future Ready

23. What will be the next figure in the following sequence

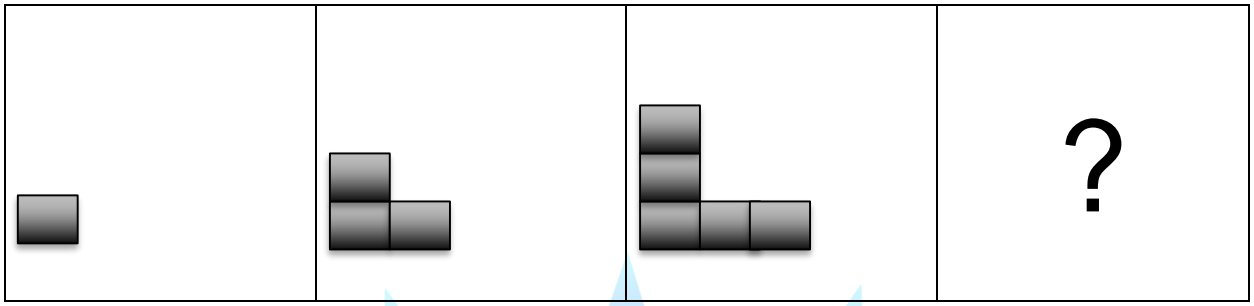

a.

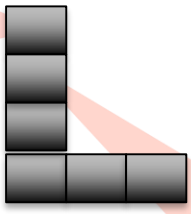

b.

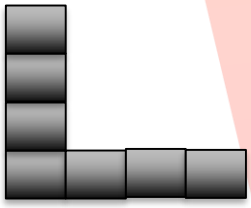

c.

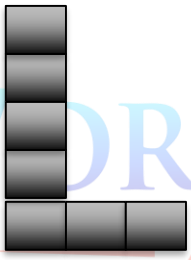

d.

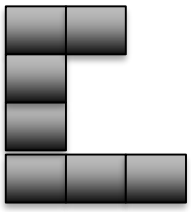

WORLD OLYMPIADS ASSOCIATION
Be Future Ready